SET NO . 1

Exam ID.

Candidates must write the Set No. on the title page of the OMR Sheet.

DAV PUBLIC SCHOOLS,ODISHA ZONE –I
PA-II EXAMINATION, 2021-22

- **Check that this question paper contains 10 printed pages.**
- **Set number given on the right hand side of the questions paper should be written on the OMR SHEET by the candidate.**
- **Check that this question paper contains 60 questions.**

CLASS – XII
SUB: GEOGRAPHY(029)

Time: 90 Minutes **Maximum Marks:35**

GENERALINSTRUCTIONS

1. *The Question Paper contains three sections (A, B & C).*
2. *Section A has 24 questions.Attemptany20 questions.*
3. *Section B has 24 questions. Attempt any 20 questions (Map Section (Q. No. 25-29) is mandatory to attempt).*
4. *Section C has 12 questions. Attempt any 10 questions. (First Part of C Section (Source based has 4questions (Q. No. 49-52) and all need to be attempted).*
5. *All questions carry equal marks.*
6. *There is no negative marking.*

SECTION - A

Section – A consists of 24 questions. Attempt any 20 questions from this section. The first attempted 20 questions would be evaluated.

Q1. Which one of the following statements does not describe Geography?

A. An integrative discipline.
B. Study of the inter-relationship between humans and environment.
C. Subjected to dualism.
D. Not relevant in the present time due to the development of technology.

Q2. Which approach was supported by Vidal de la Blache?

A. Determinism B. Possibilism C. Humanism D. Welfare approach.

Q3. Which one of the following is not an area of the sparse population?

A. The Atacama B. Equatorial Region
C. South-East Asia D. Polar Regions.

Q4. Which one of the following is not a fact?

A. Human population increased more than ten times during the past 500 years
B. Nearly 80 million people are added to the world population each year
C. It took 100 years for the population to rise from five billion to six billion
D. Population growth is slow in the first stage of demographic transition.

Q5. The gathering is practised in:

A. Amazon Basin B. Ganga Basin
C. Hwang Ho Basin D. Nile Basin..

Q6. Which of the tribes practice Transhumance?

A. Pygmies B. Red Indians C. Bakarwals D. Masai

Q7. Fazendas are used for growing:

A. Tea B. Coffee C. Cocoa D. Sugarcane

Q8.Which among the following statements is/are correct about Human Settlements?

1. A human settlement is defined as a place inhabited more or less permanently.

2 The houses may be designed or redesigned, buildings may be altered, functions may change but settlement continues in time and space. Select the correct code from the options given below:

A. Only 1 B. only 2 C. Both 1 and 2
D. Statement 1 is correct . Statement 2 correctly explains statement 1.

Q9. When was the first Human Development Report published by the UNDP?

A. 1970 B. 1980 C. 1990 D. 1995

Q10. Which state has the highest percentage of people below the poverty line?

A. Bihar B. Odisha C. Andhra Pradesh D. Assam

Q11. Which of the following is not a pillar of Human Development?

A. Equity B. Equality C. Productivity D. Sustainability

Q12. The – is chosen as an indicator to assess health in Human Development.

A. Purchasing power B. Knowledge C. Vaccination level D. Life expectancy

Q13. Identify the region where primitive subsistence agriculture is known as Milpa'.

A. North eastern states of India B. Central America
C. Indonesia D. Malaysia

Q14 The average density of population of India (2011) is per km.

A. 216 B. 382 C. 221 D. 324

Q15.Which of these states are correctly arranged in terms of ground water utilization (high to low) ?

A. Kerala, Punjab, Uttar Pradesh B. Punjab, Uttar Pradesh , Kerala
C. Kerala, Uttar Pradesh, Punjab D. Punjab, Kerala, Uttar Pradesh

Q16.Which of the following are the main objectives of the Jal Kranti Abhiyan

1.Water conservation and artificial recharge
2.Creating mass awareness
3.Reducing ground water pollution

A. 1 and 2 B. 1, 2,and 3 C. 2 and 3 D. 1 and 3

Q17. Which of the following steps can be taken to improve the level of Human Development?

A. Increasing literacy levels B. Providing Health facilities
C. Having more enrolment ratio D. All of the above

Q18. .Due to which reason were Mediterranean regions among the most favorable places to live since human history?

A. Fertile soil B. Industrial Development
C. Transport facilities D. pleasant climate

Q19.Which of these are the characteristics of semi-clustered settlements ?

1.They are formed by fragmentation of a large compact village.
2.The land owning dominant community occupies the central portion of the main village.
3.They are found in lower portions of mountain slopes.

Codes

A. 1 and 2 B. 1, 2 and 3 C. 2 and 3 D. 1 and 3

Q20.Which one of the following groups of states has been arranged in sequence of their ranks in terms of population distribution (census 2011)?

A. Karnataka ,Andhra pradesh, Tamil nadu, Uttar Pradesh
B. Uttar Pradesh, Maharastra,Bihar,West Bengal
C. Maharastra, Tamil nadu, Uttar Pradesh, West Bengal
D. Uttar Pradesh ,West Bengal ,Bihar, Rajathan

Q21.The act of leaving one's own country to settle into another country is known as_____

A. Emigration B. Immigration C. Internal-migration D. outsider

Q22.Which pillar of Human Development stresses on opportunities for future Generations?

A. Empowerment B. Equity C. Productivity D. Sustainability

Q23. Which of the following is an example of an educational town?

A. Pushkar B. Pilani C. Jodhpur D. Katni

Q24. Which region is famous for the cultivation of tulip flowers which are exported all over the world

A. Denmark B. India C. Netherland D. Spain

SECTION-B

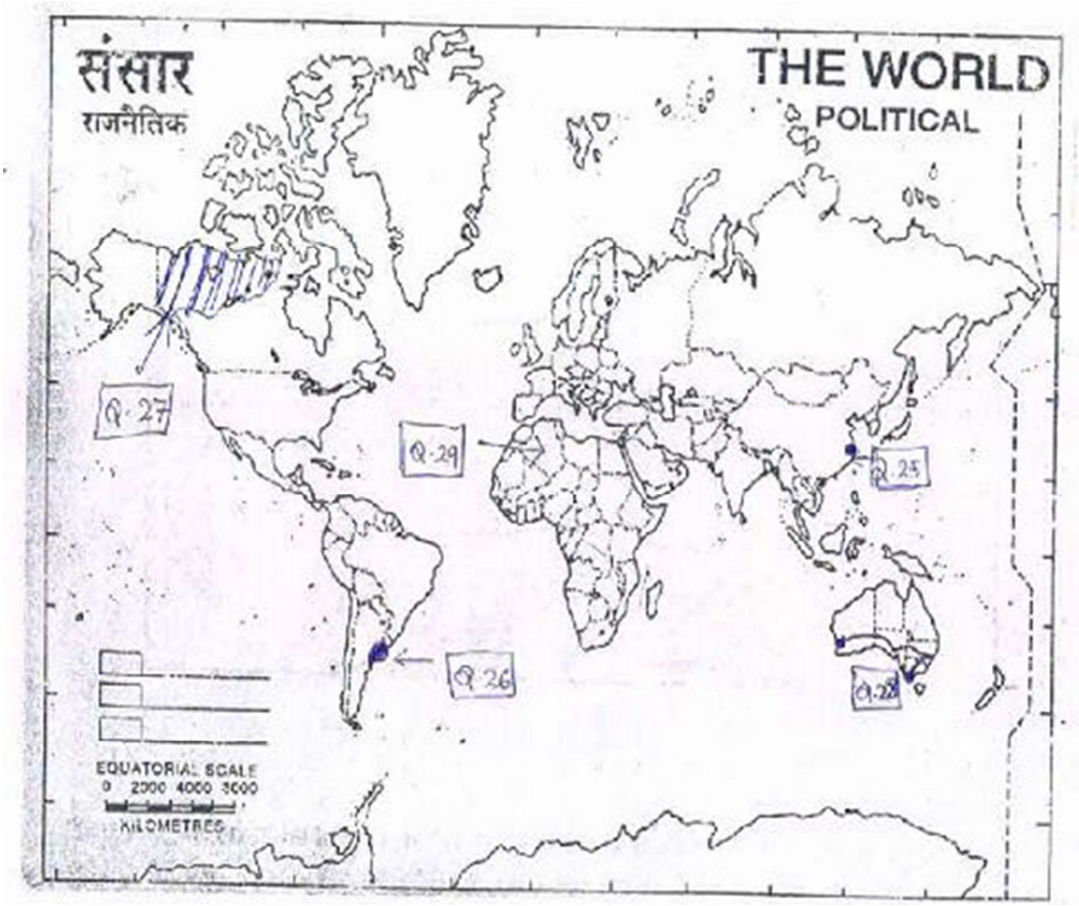

Section – B consists of 24 questions. Attempt any 20 questions from this section. The first attempted 20 questions would be evaluated. Question No. 25-29 are based on Map which are mandatory to attempt.

Q25. Which one of the following is a mega city?

A. Tokyo B. Sahnghai C. Sao Paulo D. Canton

Q26.Which one of the following is a region of Extensive commercial grain farming?

A. Pampas B. Prairies C. Downs D. Velds

Q27.Which one of the following is a region of North America practicing subsistence gathering?

A. Great Lake B. Prairies C. North Canada D. Mexico

Q28.Which of the following terminal stations connect Trans-Australian Railway?

A. Perth and Sydney B. Perth and Melbourne
C. Halifax and Montreal D. Calgary and Vancouver

Q29.Choose the country with the largest Geographical area on the African Continent.

A. Algeria B. Sudan C. Egypt D. South Africa

Question number 30-48(Attempt any 15)

Q30. What type of rural settlements are most commonly found in the Northern plains of India?

A. Clustered B. Dispersed C. Fragmented D. Hamleted

Q31.Match the following pairs correctly and choose the correct answer.

List I(type)	List II(town)
A. Industrial town	1.Pachmarhi
B. Satellite town	2.Hugli
C. Tourist town	3.Ujjain
D. Cultural town	4.Ghazibad

	A	B	C	D
A.	2	4	1	3
B.	3	1	4	2
C.	3	2	1	4
D.	4	2	1	3

Q32. The Human Poverty Index measures the _____ level of Human Development.

A. Attainments B. Shortfall C. awareness D. decline

Q33.Who among the following gave the concept of 'Traffic Signal Lights' in his approach in Human Geography

A. Ratzel B. Ellen C Semple
C. Paul Vidal de la Blache D. Griffith Taylor

Q34.Which type of farming is based on the social ownership of means of production?

A. Cooperative farming B. Collective farming
C. Mixed farming D. Dairy farming

Q35. Human Geography deals with which of the following aspects?

A. Physical environment B. Socio-Cultural environment
C. Both (a) and (b) D. None of these

Q36.Match the following correctly and choose the correct option.

List I	List II
A. Water(prevention and control pollution)act	1.1986
B. Environment protection act	2.1974
C. The water cess act	3.2002
D. National water policy	4.1977

Codes

	A	B	C	D
A.	3	4	1	2
B.	2	1	4	3
C.	1	4	2	3
D.	3	1	4	2

Q37.Which of these is true about rural settlements-

1.They are sparsely populated
2.Population of rural settlements is engaged in secondary activities.
3.Rural settlement provides raw materials to occupations in the urban areas.

A. 1 and 2 B. 1 and 3 C. 1,2 and 3 D. 2 and 3

Q38._____ is the type of farming practised in the American Prairies

A. Subsistence Agriculture B. Plantation Agriculture
C. Extensive commercial grain framing D. Intensive Subsistence agriculture

Q39.The groundwater resources in some parts Bihar and West Bengal are contaminated with_____

A. Fluorides B. Chlorides C. Arsenic D. Selenium

Q40. Who wrote these lines:

"SAR ZAMIN-E-HIND PAR AQWAM-EALAM KE
CARVAN BASTE GAYE, HINDOSTAN BANTA GAYA."

A. Faiz B. Gorakhpuri C. Josh D. Akbar

Q41. What work was done by Indian Migrants in West Indies?

A. Mining B. Industries C. Plantation farming D. Horticulture

Q42.What was the reason for migration from India to Middle-East?

A. Agriculture B. Mining C. Increase in oil production
D. Favorable climate

Q43.Match the following

LIST-I(Aspects)	LIST-II(Consequences)
A. Economic	1.Age selective migration
B. Demographic	2.Diffuses cultures
C. Social	3.Problems of air pollution
D. Environmental	4.Flow of remittances

Codes

A	B	C	D

A. 3 2 1 4
B. 4 1 2 3
C. 1 2 3 4
D. 2 4 1 3

Q44. Which stream, female migration is highest?

A. Rural to Rural B. Rural to Urban
C. Urban to Urban D. Urban to Rural

Q45.Complete the table

CLASS	POPULATION SIZE
I	1,00,000 and more
III	(A)
VI	Less than 5000

A. 50,000 – 99,999 B. 20,000 – 49,999
C. 10,000- 49,999 D. 5000 – 9,999

Q46.Match the following:

Period	Demographic Characteristics
A.1901-1921	1.Stagnant population
B.1951-1981	2.Population Explosion
C.1981-Present	3.Steady growth of population
D.1921-1951	4.Decline in growth of population

	A	B	C	D
A.	1	2	4	3
B.	2	1	3	4
C	4	1	2	3
D.	1	2	3	4

Q47.From which neighbouring countries, maximum migrants come to India?

A. Pakistan B. Bangladesh C. Nepal D. Sri Lanka

Q48.Which one of the following is the main reason for male migration in India?

A. Education B. Business C. Work and Employment D. Marriage

SECTION-C
SOURCE BASED QUESTIONS

Section – C consists of 12 questions. Question No. 49-52 are compulsory to attempt.

Watershed Development in Ralegan Siddhi, Ahmadnagar, Maharashtra: A Case Study

Ralegan Siddhi is a small village in the district of Ahmadnagar, Maharashtra. It has become an example for watershed development throughout the country. In 1975, this village was caught in a web of poverty and illicit liquor trade. The transformation took place when a retired army personnel, settled down in the village and took up the task of watershed development. He convinced villagers about the importance of family planning and voluntary labour; preventing open grazing, felling trees, and liquor prohibition. Voluntary labour was necessary to ensure minimum dependence on the government for financial aids. "It socialized the costs of the projects." explained the activist. Even those who were working outside the village contributed to the development by committing a month's salary every year. Work began with the percolation tank constructed in the village. In 1975, the tank could not hold water. The embankment wall leaked. People voluntarily repaired the embankment. The seven wells below it swelled with water in summer for the first time in the living memory of the people. The people reposed their faith in him and his visions. A youth group called Tarun Mandal was formed. The group worked to ban the dowry system, caste discrimination and untouchability. Liquor distilling units were removed and prohibition imposed. Open grazing was completely banned with a new emphasis on stall-feeding. The cultivation of water-intensive crops like sugarcane was banned. Crops such as pulses, oilseeds and certain cash crops with low water requirements were encouraged. All elections to local bodies began to be held on the basis of consensus. "It made the community leaders complete representatives of the people." A system of Nyay Panchayats (informal courts) were also set up. Since then, no case has been referred to the police. A Rs.22 lakh school building was constructed using only the resources of the village. No donations were taken. Money, if needed, was borrowed and paid back. The villagers took pride in this self-reliance. A new system of sharing labour grew out of this infusion of pride and voluntary spirit. People volunteered to help each other in agricultural operation. Landless labourers also gained employment. Today the village plans to buy land for them in adjoining villages. At present, water is adequate; agriculture is flourishing, though the use of fertilisers and pesticides is very high. The prosperity also brings the question of ability of the present generation to carry on the work after the leader of the movement who declared that, "The process of Ralegan's evolution to an ideal village will not stop. With changing times, people tend to evolve new ways.

Q49.Ralegan Siddhi was facing which problems during 1975 ?

A. Pollution and degradation B. Poverty and illegal liquor trade
C. Water deficiency D Dowry system

Q50.Which of these measures completely transformed the village ?

A. Rainwater harvesting B. Afforestation

C. Watershed development D. Nyay panchayat

Q51.Due to the transformation of Relegan Siddhi, Which of these benefits were observed ?

A. Self reliance B. Water Conservation

C. Removal of social evils D. All of the above

Q52. Tarun Mandal was formed for which of these purposes ?

A. Environmental transformation B. Political transformation

C. Social transformation D. Economic transformation

GRAPH BASED QUESTION

Attempt any THREE from Question No. 53-56.

Study the following graph and answer the questions that follow.

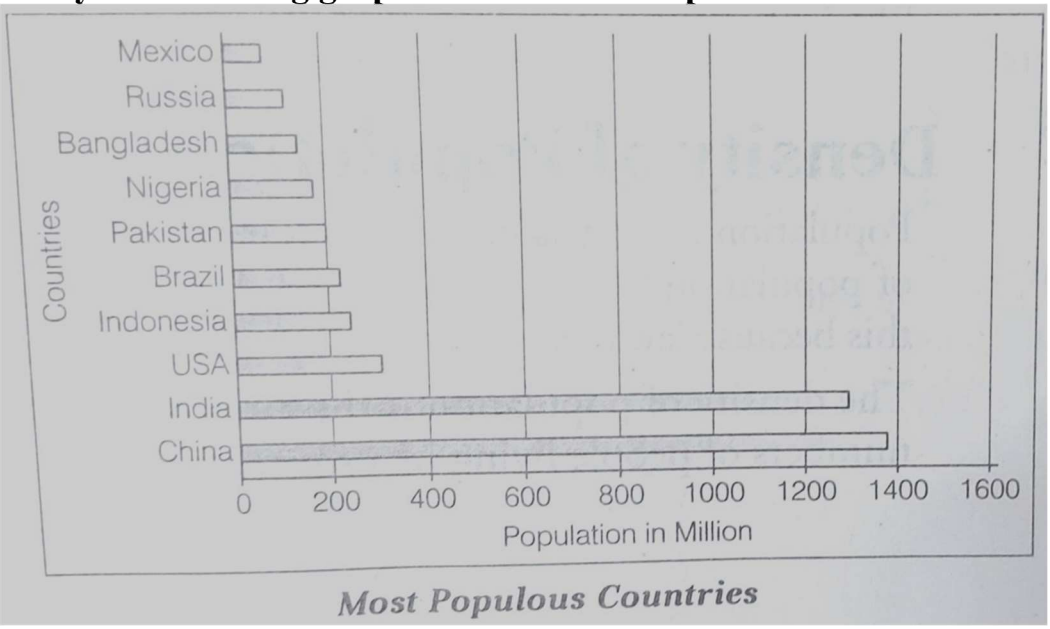

Q53.Out of the 10 most populous countries of the world ,how many are located in Asia?

A. Seven B. Six C. Four D. Five

Q54.Which factors affect population distribution

A. Climate B. Landforms C. Soil D. All of these

Q55.The fifth most populous country is located in which continent?

A. North America B. South America C. Africa D. Europe

56. Density of Population can be calculated by

A) $\frac{Area}{Population}$ B)Area x population

C) $\frac{Population}{Area}$ D)Land size x Population

DATA BASED QUESTION
Attempt any THREE from Question No. 57-60.

Study the table carefully and answer the questions that follow.

Religious communities of India ,2011

Religious Groups	2011	
	Population (in millions)	%of Total
Hindus	966.3	79.8
Muslims	172.2	14.2
Christians	27.8	2.3
Sikhs	20.8	1.7
Buddhists	8.4	0.7
Jains	4.5	0.4
Other religions and persuasions (ORP)	7.9	0.7
Religion not stated	2.9	0.2

Q57.Which religious community forms the largest minority in India?

A. Christians B. Sikhs C. Buddhists D. Muslims

Q58. Buddhists are concentrated mainly in urban areas of

A. Gujrat B. Maharastra C. Punjab D. Goa

Q59. Hindu religious group does not form a majority in which state/union territory

A. West Bengal B. Jammu and Kashmir

C. Tripura D. Haryana

Q60.Hindus and Muslims together account for what % of India's population?

A. 91% B. 98% C. 94% D. 85%

********** **ALL THE BEST** **********