KINDERGARTEN

Holiday homework for winter vacation

(2015-2016)

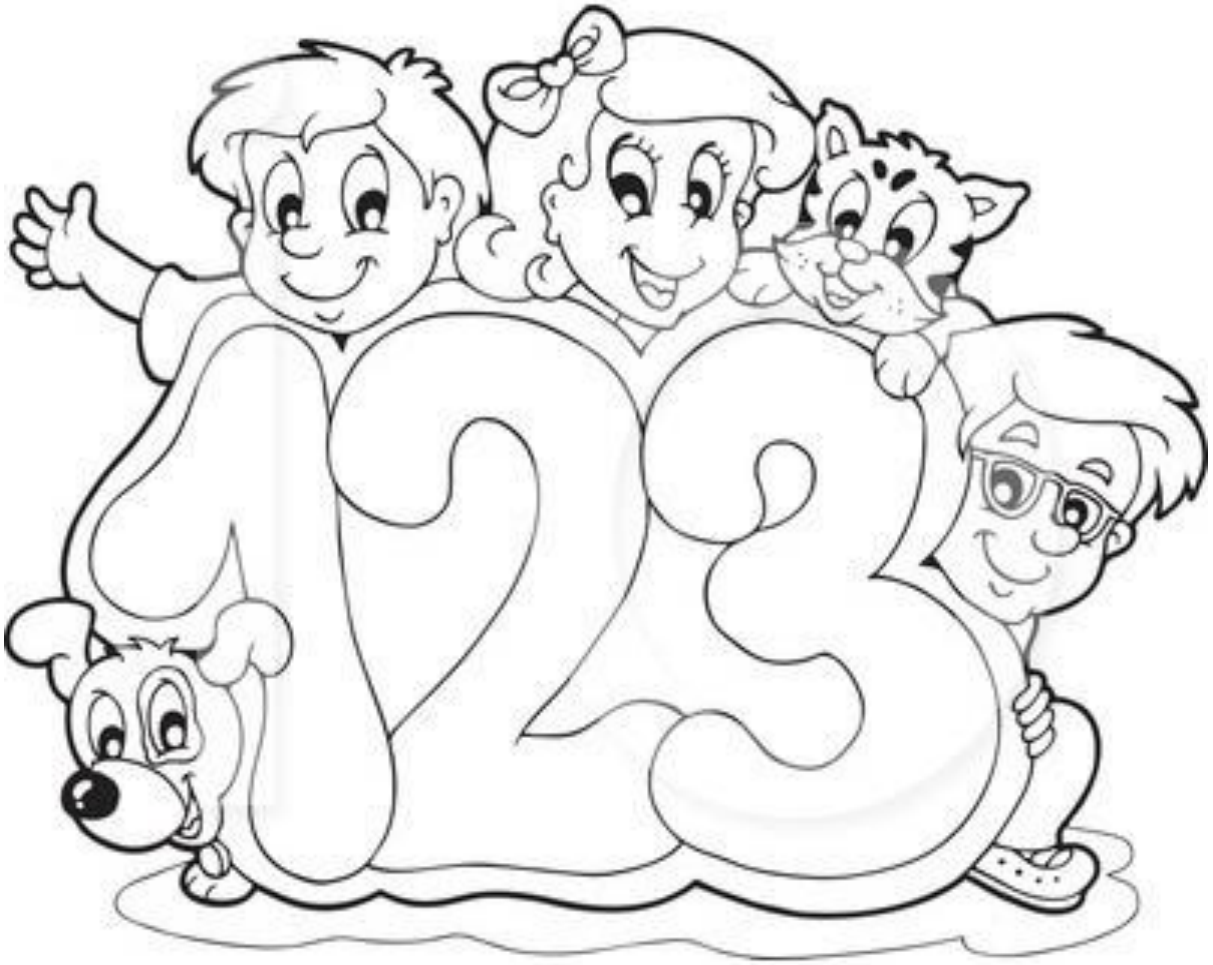

YIPPEE HOLIDAYS! FUN TIME.

Winter is the time for comfort, warmth and happiness with our loved ones. We do not remember holidays, we remember moments. So in these holidays lets create some beautiful moments with kids with the help of some fun activities.

Prepare the below mentioned art and craft work according to the section of your ward:-

Pre -School

Mango- Make a "Wall hanging" with bangles.

-Prepare a model on any one "source of water".

Apple-Make a "Castle" using icecream sticks.

-Prepare a model on any one "mode of transport".

Strawberry-Make a "Wall hanging" with solid shapes.

-Prepare a model on "living and non-living things".

Plum-Make a "Handmade doll" using best out of waste.

-Prepare a model on "Our Helpers".

*Note:-

- Chandelier making is compulsory for all the sections.
- Kindly submit the holiday homework by Monday. 18th January, 2016 positively.

As the holiday season approaches, may your home be filled with lots of love, laughter and togetherness.

Wishing you and your family a very happy and prosperous new year!!

DAV Public School

Sector VI, Dwarka, New Delhi

Ref.no. _____ Date _____

Subject- English

Name _____ Class- Pre School____

- See the picture and write the initial letters.

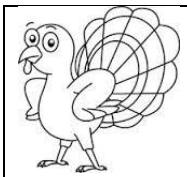	
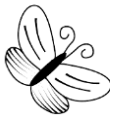	
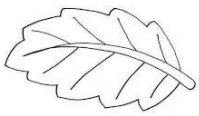	
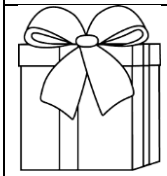	

- Write the missing letters.

a		**c**		**e**
	g		**i**	
k		**m**		**o**

- Draw 2 pictures of each alphabet.

b		
n		
q		

- Match the following.

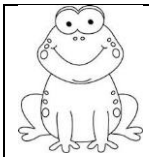	c
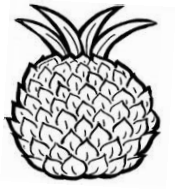	f
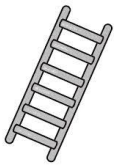	p
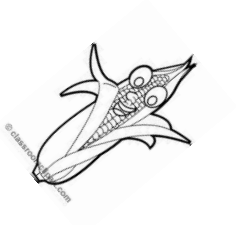	l

- Write a-r

DAV Public School

Sector VI,Dwarka,New Delhi

Ref.no. _____ Date _____

Subject- Maths

Name _____ Class- Pre School____

Comparison : More –Less

Which group has more objects ? (encircle)

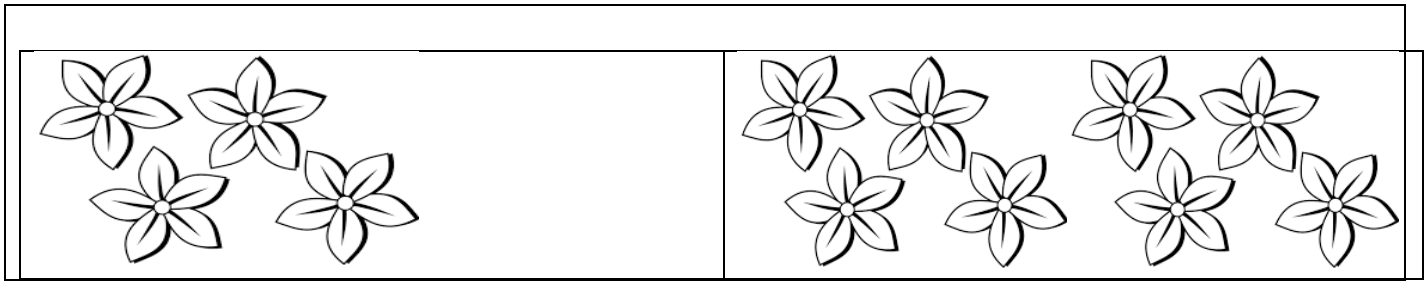

Which group has less objects ? (encircle)

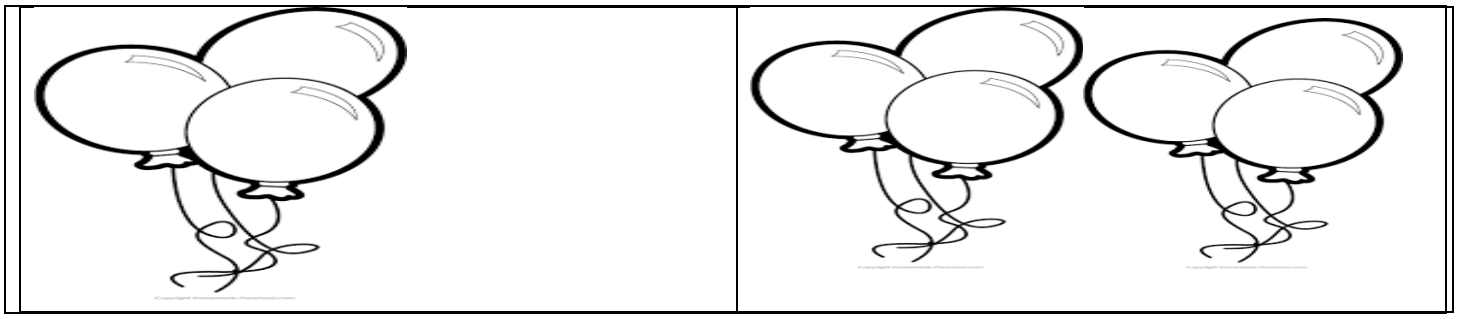

Match the shapes to the correct objects .

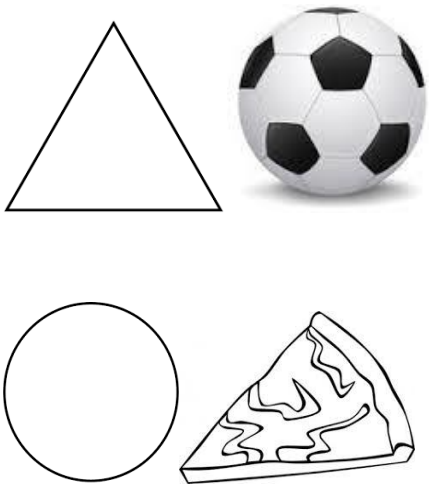

Write missing numbers in the blanks .

1		3		5		7		9

Cross out the one that is different.

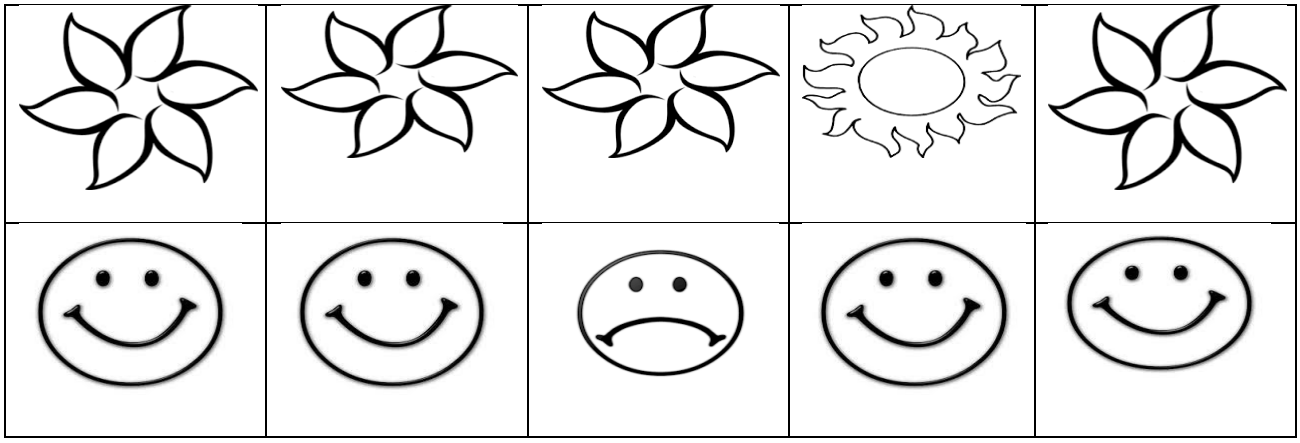

Colour the fat object.

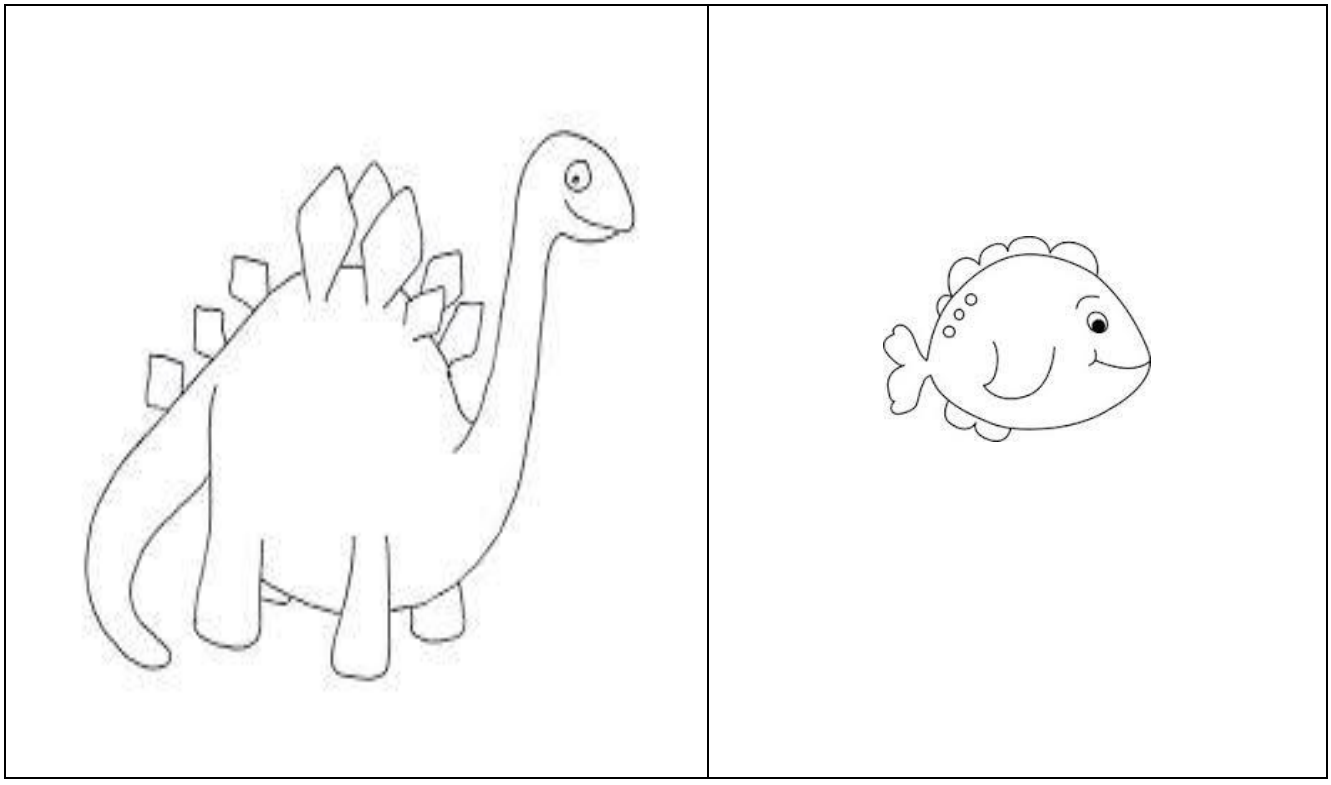

Count and write in the box given below.

	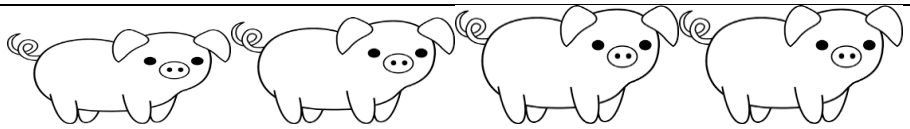
	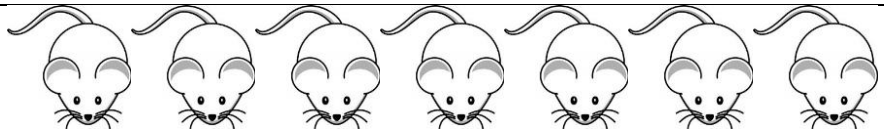
	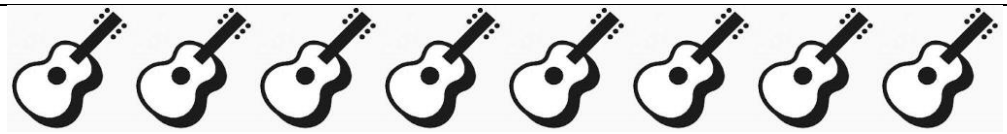
	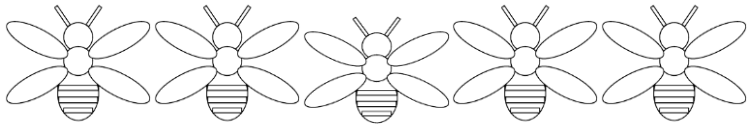
	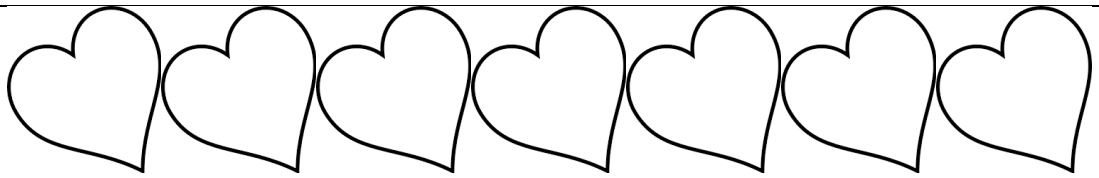

DAV Public School

Sector VI, Dwarka, New Delhi

Ref.no. _____ Date _____

Subject- EVS

Name _____ Class- Pre School ____

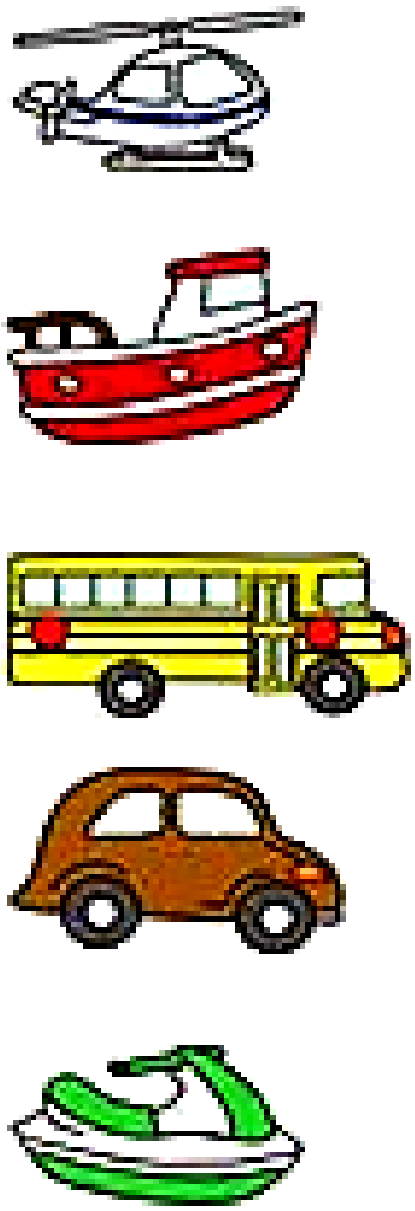

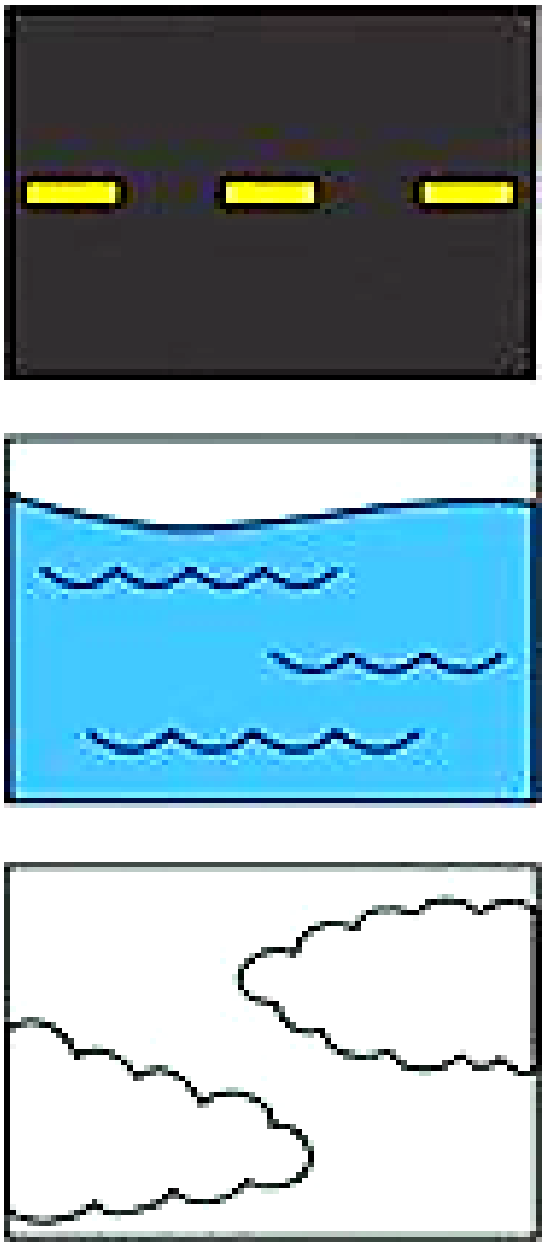

Draw a line from the mode of transport to the place it travels.