DAV Public School

Sector-VI, Dwarka, New Delhi-110075

HOLIDAYS' HOMEWORK - AUTUMN BREAK (2015-16)

Class IV

ENGLISH

Q1. On an A4 size sheet, draw a scene of Dusshera celebration and on the other side of the sheet, write ten sentences on the same. Give a suitable title to it.

Q2. Visit the link given below and listen to the audio clip. Then click on the tabs of Vocabulary, Yes/No Questions, Cloze, Crossword and Dictation provided at the bottom of the opened link and attempt them.

Link - http://www.eslyes.com/eslread/ss/s004.htm

हिंदी

1. भाषा - माधुरी में दिए गए चतुर चित्रकार नामक पाठ को कहानी के रूप में चित्र सहित लिखिए |

2. रामायण में आए अपने पसंदीदा पात्र पर दस पंक्तियाँ लिखिए |

3. दिया गया प्रदत्त - कार्य पूरा करके H - 1 कॉपी में चिपकाए |

MATHS

ACTIVITY

Students will measure the weight of their friends and family members by using weighting machine and they will arrange their observations in the table given below. They will record at least 10 observations.

S No	Name	weight in kg	Weight in grams
1			
2			
3			
4			

Name : _____ Score : _____

Measuring Weight

Calculate the weight.

1) 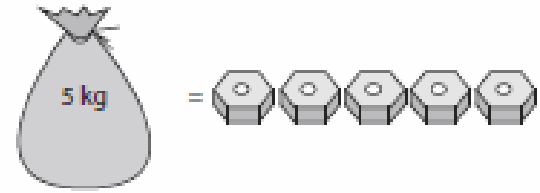

Weight of each = _____ kg

2) 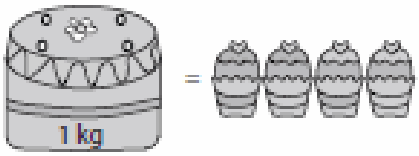

Weight of each = _____ g

3) 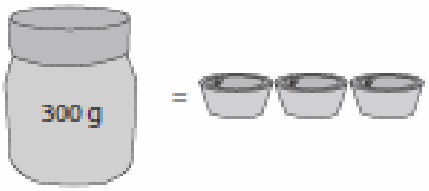

Weight of each = _____ g

4) 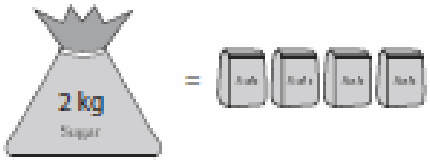

Weight of each = _____ g

5) 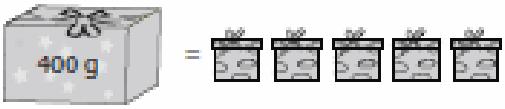

Weight of each = _____ g

6) 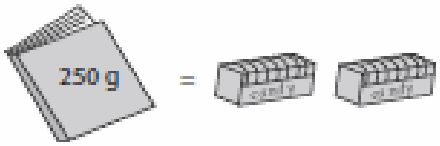

Weight of each = _____ g

7) 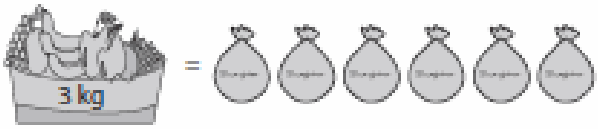

Weight of each = _____ g

Name : _____ Score : _____

Measuring Weight

Measure the weight of each object.

1)

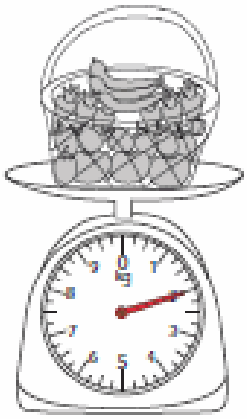

_____ kg

2)

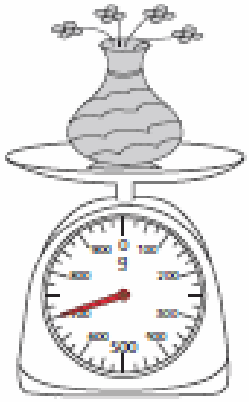

_____ g

3)

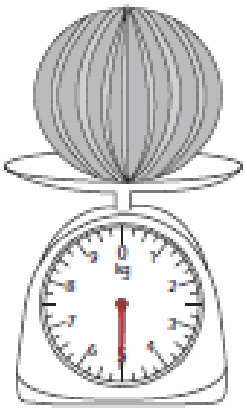

_____ kg

4)

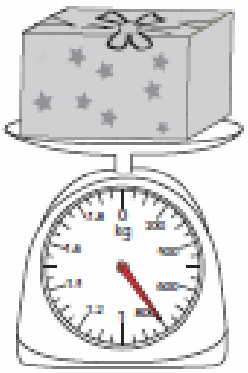

_____ g

5)

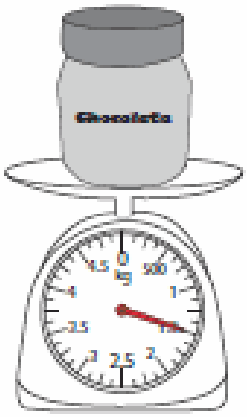

_____ kg

6)

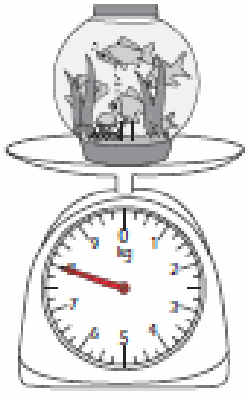

_____ kg

7)

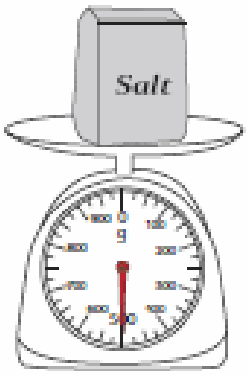

_____ g

8)

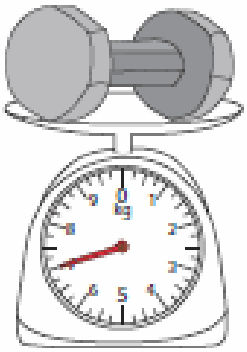

_____ kg

9)

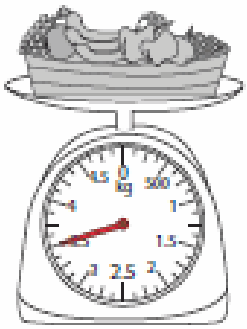

_____ kg

- **To enhance the mathematical skills, students are advised to do practice of the concept of weight from the link given below.**

  https://in.ixl.com/math/class-iv

SCIENCE

Festival time always leads us to indulge in excessive eating. Let us celebrate Dussehra in a healthy way by following a healthy diet plan.
Present your work neatly in a scrapbook.
Q-1.

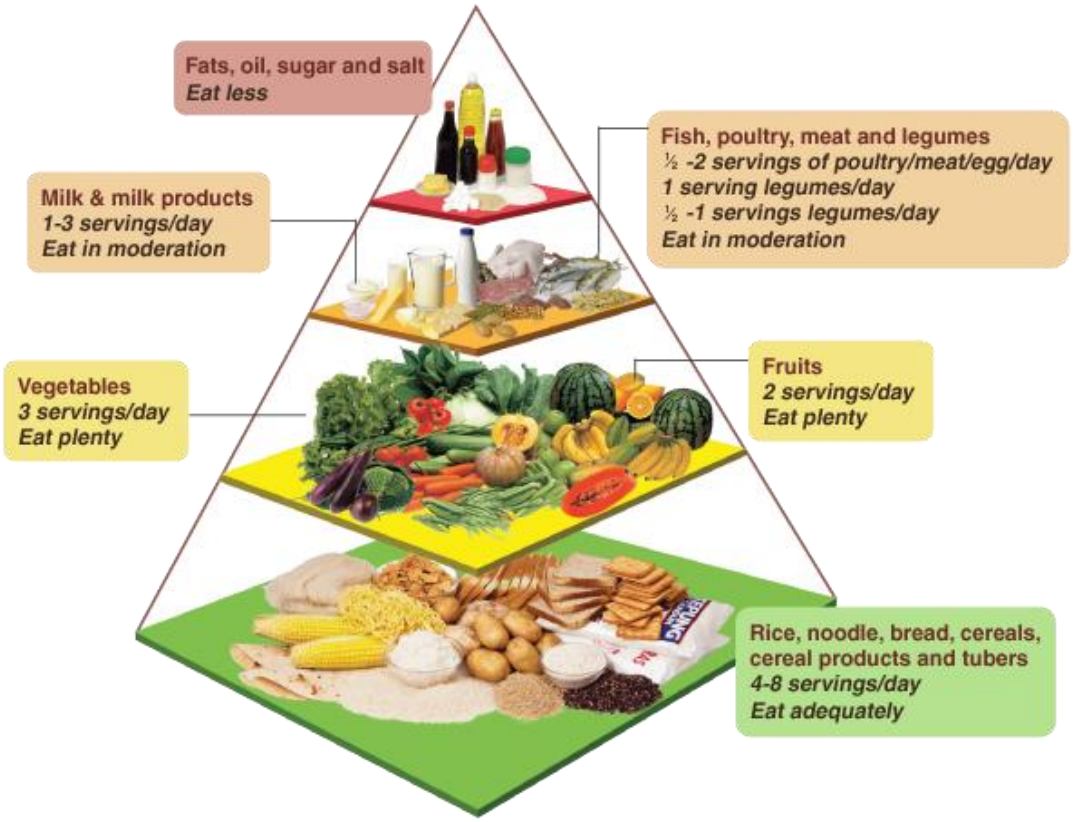

Plan a menu (breakfast , lunch and dinner) for your family for 3 days based on the information given in the food pyramid shown below. Write day wise menu neatly in columns.

Q-2. You are aware that we need food and water to live. But our body also needs exercise and rest to stay healthy. Play the game given in the link below and find how these factors are linked. Write your observation in 3-4 sentences.

http://www.sciencekids.co.nz/gamesactivities/healthgrowth.html

SOCIALSCIENCE

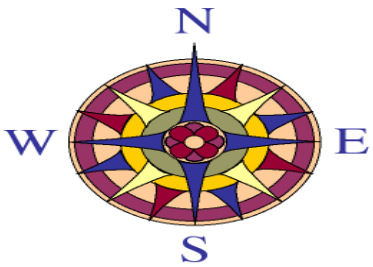

A. ANSWER IN ONE WORD:

1.When you face the rising sun, which direction is to your right?

2.What is a book of maps called?

3.What do symbols represent on a map?

4. Draw a road sign that shows-No Horn.

B. Identify the following pictures and write its name:

a. _____ **b.**_____ **c.** _____

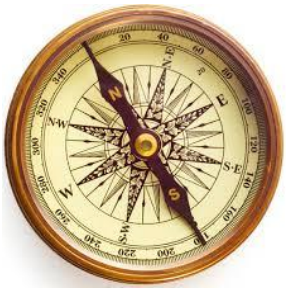

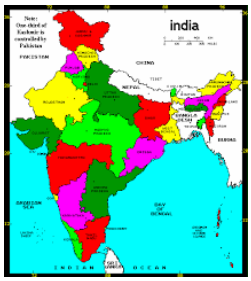

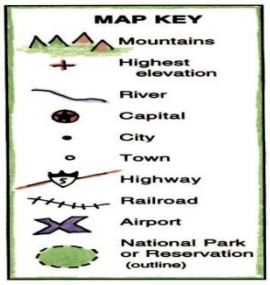

C.Fill in the blanks.

1.Blue colour of a map indicates_____.

2.There are _____ cardinal directions.

3.A sketch is a diagram drawn from _____.

4.The cardinal directions are also written as_____.

D. On a political map of India, label and colour two states in each directions-

- North
- East
- West
- South

E. Take a A4 size paper and draw two circles as shown below. Then mark the cardinal and the intermediate directions in the circles. Draw different objects in each directions and colour them. The objects may be-

- School
- Temple
- lake
- Tree
- Bench
- Ice cream shop
- Park
- Sign board

1.

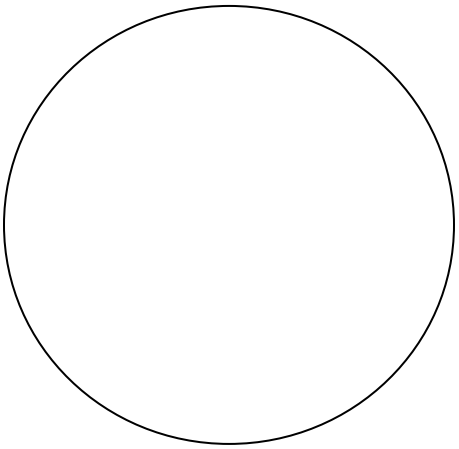

Cardinal directions

2.

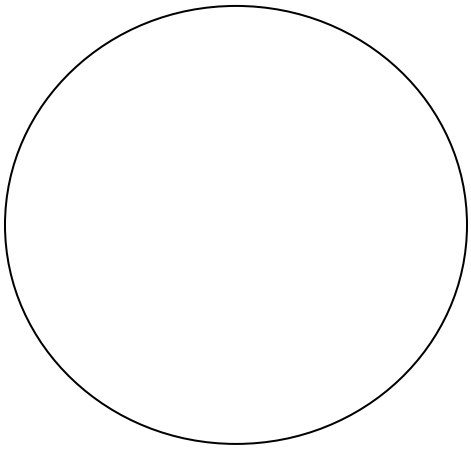

Intermediate directions