HANSRAJ MODEL SCHOOL , PUNJABI BAGH

CLASS IV

SOCIAL SCIENCE SPECIAL ASSIGNMENT(2017-2018)

L- 5 BRICKS AND BRIDGES

Q1. Classify the types of bridges constructed at the following places and why?

Situation	Types of bridges	Reason
Between mountains		
Across a river		
To ease road traffic		

Q2. Define the following terms:-

a) Bridges:_____

b) Mining:_____

c) Mould:_____

d) Kiln:_____

Q3. Answer the following:-

a) Write two benefits of modern building material.

_____

b) Define cantilever bridges

_____

Q4. Give differences between:-

Temporary houses and permanent houses

Q5. <u>Give one word answer:</u>

a) Lokhan's house is made up _____
b) Material used in making Permanent houses are_____
c) Lokhan lives _____
d) Bricks were also made by_____

Q.6

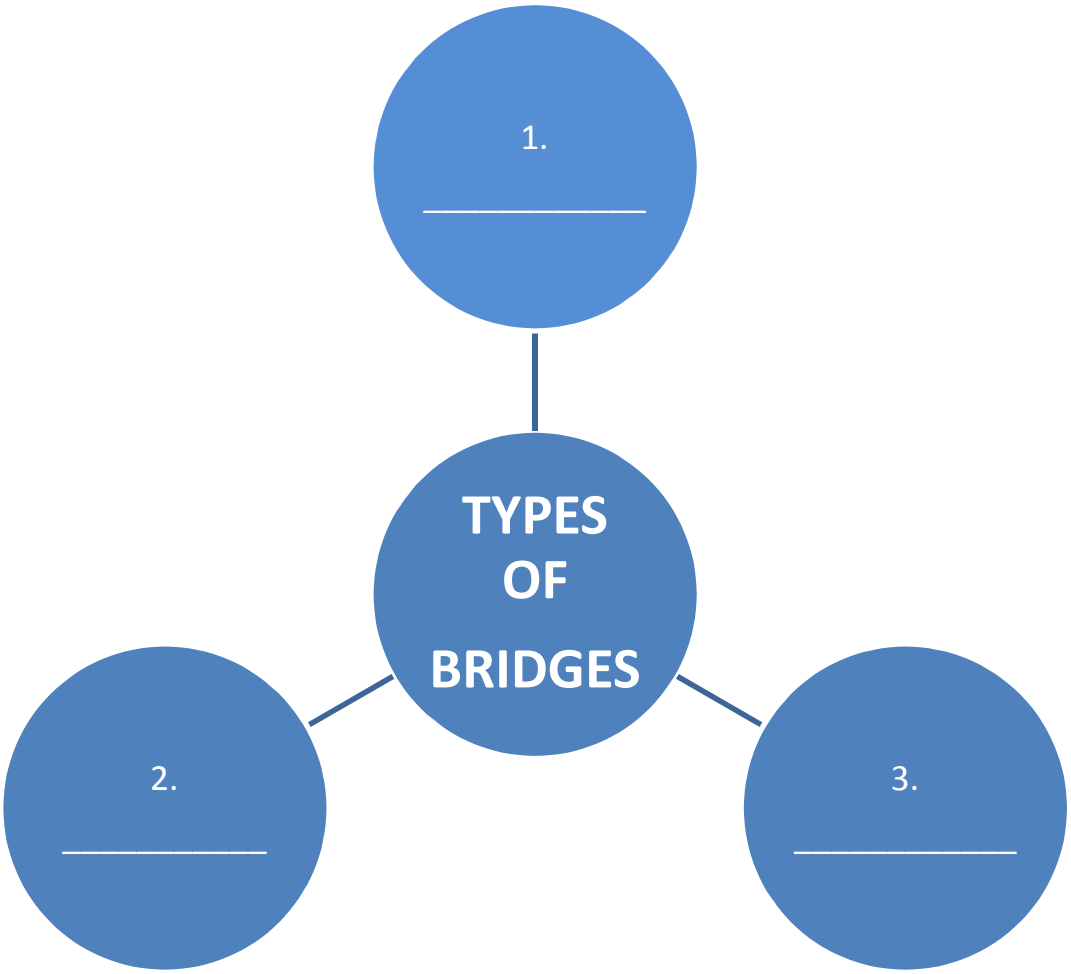

<u>Complete the following web chart:-</u>

Q.7 <u>Complete the following brick making process:-</u>

1. CLAY IS MINED AND STORED IN THE OPEN STAGE
STAGE_____

↓

2._____
_____
STAGE TEMPERING

↓

3. A LUMP OF MIXTURE IS TAKEN, ROLLED IN SAND & PUT IN A MOULD
STAGE_____

↓

4_____
_____
STAGE DRYING

↓

5. THE BRICKS ARE ARRANGED IN KILN FOR BAKING
STAGE _____

HANSRAJ MODEL SCHOOL, PUNJABI BAGH
CLASS-IV
SOCIAL SCIENCE SPECIAL ASSIGNMENT(2017-2018)
L-6 WASTE MANAGEMENT

Q1. List the advantages of a clean surroundings over dirty surroundings.
Ans._____
_____
_____
_____
_____
_____

Q2

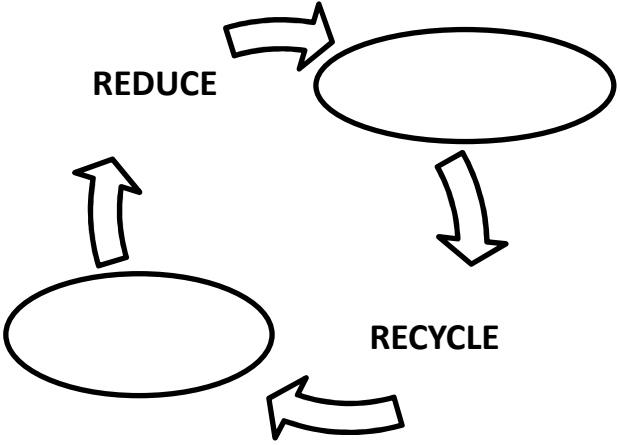

Complete the cycle of waste management:-

Q3. Complete the following web charts.
a)

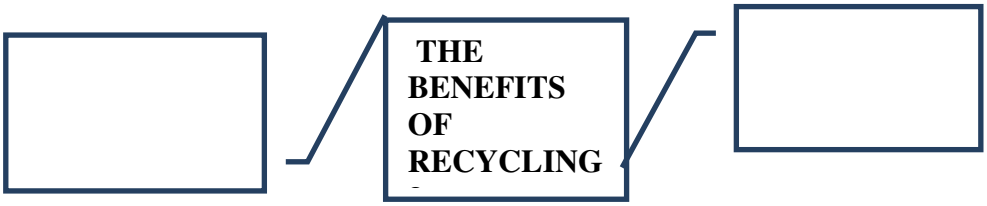

b)

c)

TWO METHODS OF WASTE DISPOSAL

Q4. Classify the following into biodegradable and non biodegradable wastes

Fruit peels, Eggshells, Paper, Aluminum foil

BIODEGRADABLE WASTE

1_____

2_____

NON-BIODEGRADABLE WASTE

1_____

2_____

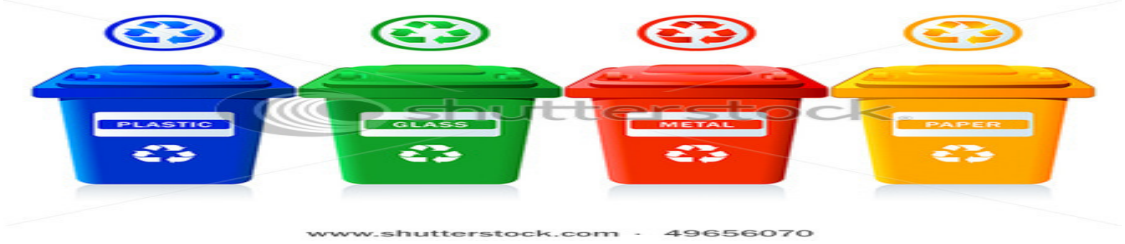

Q5. Give two points to sensitize your peer group about the hardships faced by rag pickers.
Ans._____
_____

Q6. Recently our Prime Minister Mr. NarendraModi started a campaign called Swachch Bharat Abhiyanto spread the message of cleanliness in the country. As an aware citizen of India suggest few measures that will be your contribution towards this initiative. (write 3 points)
Ans _____
_____
_____
_____
_____
_____
_____
_____

Q.7List a few ways by which you can help to reduce the amount of waste around your surroundings….

1.

2.

3.

<u>HANSRAJ MODEL SCHOOL , PUNJABI BAGH</u>

CLASS –1V
SOCIAL SCIENCE SPECIAL ASSIGNMENT(2017-2018)
LESSON 7 THE WORKS WE DO

Q1. Define the following terms:

a) **Dignity of labour:**_____
b) **Migrate:**_____
c) **Occupation:**_____

Q2. Give one difference between manual and intellectual labour. Also give two examples of each.

Manual labour	Intellectual labour

Q3. Answer the following:-

A) Two occupations that need formal training _____ , _____

B) Two factors on which choice of occupation depends _____ , _____

C) Two occupations that depend on farming _____ , _____

Q.4 Who am I ?

I use…….

A) tractor , sickle , seeds , harvester….._____

B) Wood , nails , saw , drill …….._____

C) Medicines , injection , stethoscope …._____

Q5. <u>Classify into skilled and semi-skilled</u>:-

DOCTOR, COBBLER, WASHERMAN, ENGINEER,TEACHER,DRIVER

SKILLED LABOUR	**SEMI –SKILLED LABOUR**

Q.6 <u>On the political map of India , mark the following:-</u>

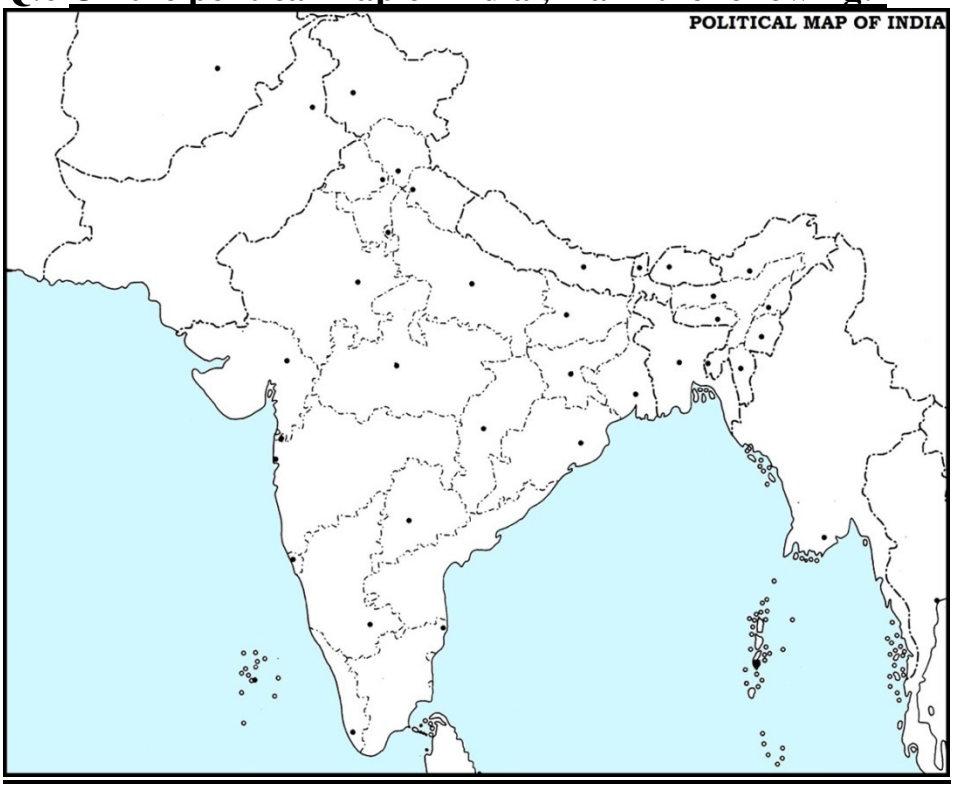

A) Farming state of India(any one)_____ ☐

B) State famous for mirror,gota ,tie and dye work(any one) _____ ☐

C) State famous for iron and steel industry_____ ☐

HANSRAJ MODEL SCHOOL , PUNJABI BAGH
CLASS-IV
SOCIAL SCIENCE SPECIAL ASSIGNMENT(2017-2018)
L-9 DIRECTIONS

Q.1

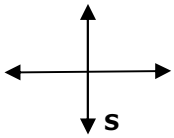

Name the missing directions.

w

Q.2 If you are going from Delhi to Jammu and Kashmir, then in which direction are you travelling?

Q.3 Compare the objects used by people for finding directions in olden times with modern times. Mention one object each.

OLDEN	MODERN

Q.4 Imagine you are sailing on a cloudy day in the open sea. Which object can you use to find the way?

Q.5 Answer the following questions:-

a) Enlist a few points to highlightthe importance of a sketch?

_____

b) Writethe advantage of using similar symbols on map all over the world.

_____

Q.6 Complete the following sentences:-

a) It is important to know directions because :-

_____

_____

b) The advantages of using a map are :-

_____

_____

Q.7 **Give differences between a Sketch and a Map**:-

Q.5

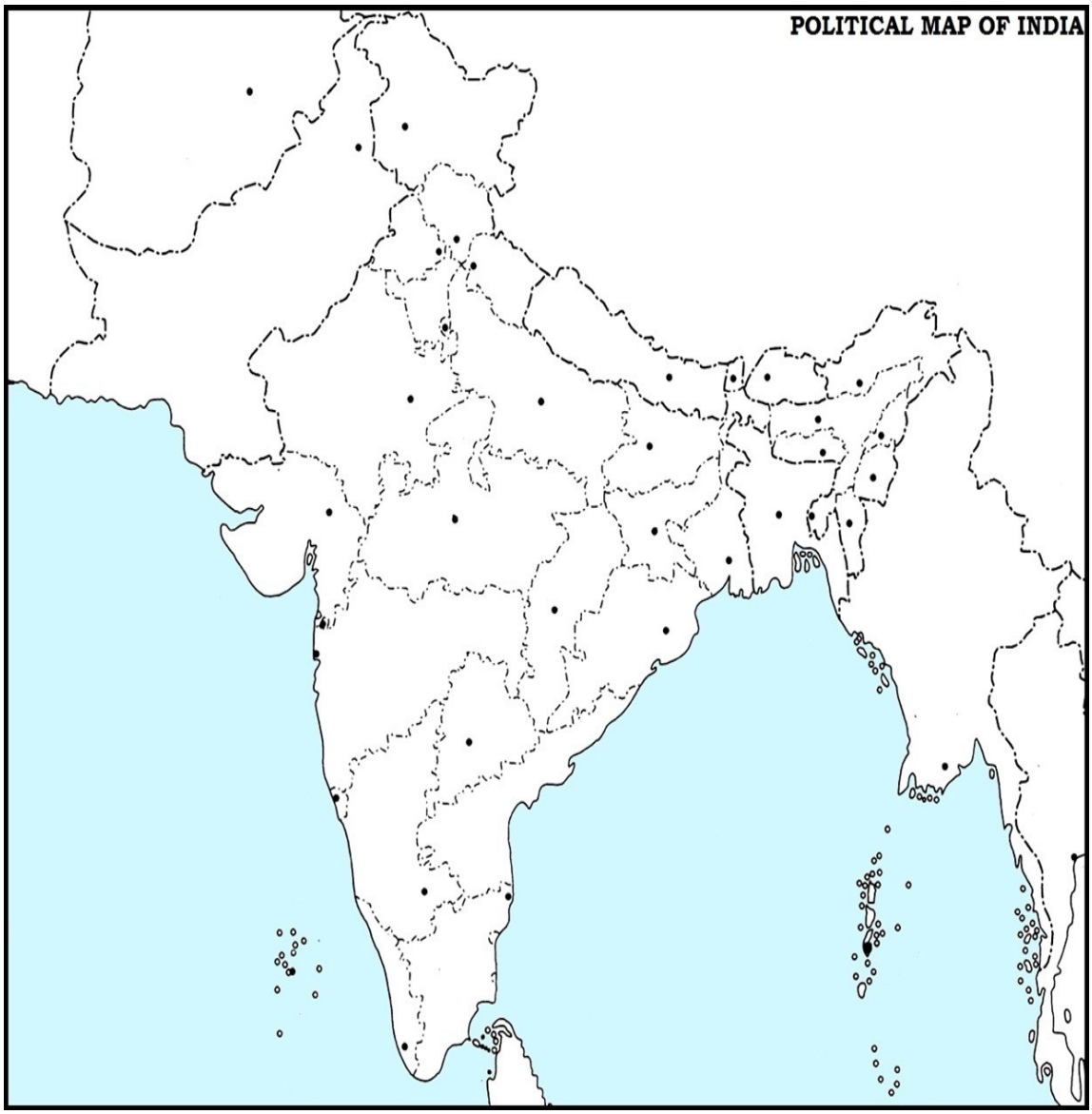

Map Work:-

a) Mark south direction
b) Mark NE direction
c) Mark one state in North direction and name it
d) Mark one neighbouring country in East direction and name it.

Q.6 **Draw the following map symbols :-**

Ruin	
Bicycle track	
Parking lot	
Stream	