HOLIDAYS HOMEWORK

1. (a) State and verify absorption law using truth table.
   (b)

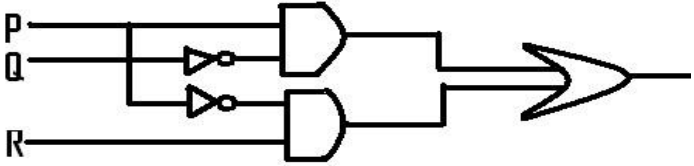

Write the equivalent Boolean Expression for the following logic circuit:

   (c)Write the POS form of a Boolean function G, which is represented in a truth table as follows

U	V	W	G
0	0	0	1
0	0	1	1
0	1	0	0
0	1	1	0
1	0	0	1
1	0	1	1
1	1	0	0
1	1	1	1

   (d) Reduce the following Boolean expression using K-map:
   H(U,V,W,Z) = ∑(0,1,4,5,6,7,11,12,13,14,15)

2. (a) State and Verify Absorption law in Boolean Algebra.
   (b) Draw a logical circuit diagram for the following Boolean Expression: A.(B+C')
   (c) Convert the following Boolean expression into its equivalent Canonical Product of sum form (POS): A.B'C + A'.B.C + A'.B.C'.
   (d) Reduce the following Boolean expression using K-map:
   F(A,B,C,D) = ∑(0,1,2,,4,5,8,9,10,11)

3. (a) State and verify De Morgan's law in Boolean Algebra.
   (b) Draw a Logical Circuit Diagram for the following Boolean Expression. X'.(Y'+Z)
   (c) Convert the following Boolean expression into its equivalent Canonical Sum of Product Form (SOP): (X'+Y+Z').(X'+Y+Z).(X'+Y'+Z).(X'+Y'+Z')
   (d) Reduce the following Boolean Expression using K-map.
   F(A,B,C,D) = ∑(0,2,3,4,6,7,8,10,12)

4. (a) State De Morgan's Theorems and verify the same using truth table.
   (b) Write the equivalent canonical product of sum expression for the following sum of product expression: **F(X, Y,Z) = ∑ (0, 2,4,5)**
   (c)

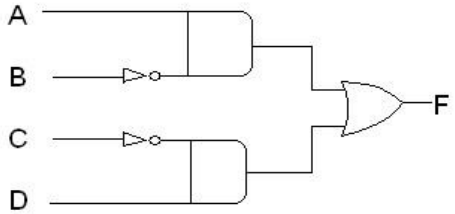

Write the equivalent Boolean expression for the following logic circuit

   (d) Reduce the following Boolean expression using K – Map :
   F(A, B, C, D,) = Π (5, 6, 7, 8, 9, 12, 13, 14, 15)

5 (a) State Distributive law and verify the same using truth table.
(b)

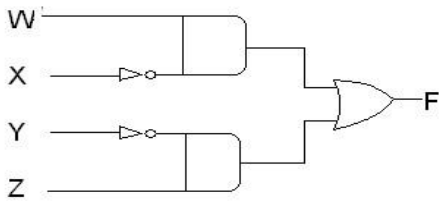

Write the equivalent Boolean expression for the following logic circuit

(c) Reduce the following Boolean expression using K – Map :
F(U, V, W, Z) = ∑(0,1,2,3,4,10,11)

6. (a) State and verify Associative Law.
(b)

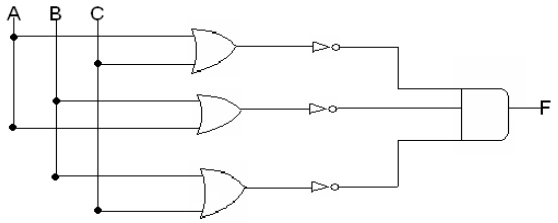

Write the equivalent expression for the following Logic Circuit :

(c) Express P +Q'R in POS form.
(d) Reduce the following Boolean expression using K – Map :
F(P, Q, R, S,) = Π (0,3,5,6,7,11,12,15)

7. (a) State and verify Distributive Law algebrically.
(b)

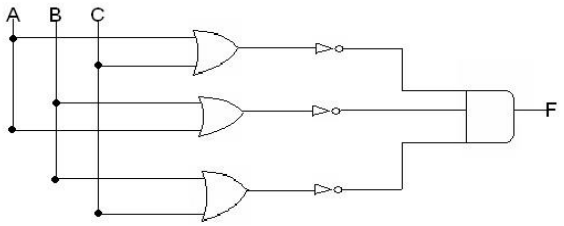

Write the equivalent expression for the following Logic Circuit :

(c) Reduce the following Boolean expression using K – Map :
F(P, Q, R, S,) = ∑(0,3,5,6,7,11,12,15)

8.

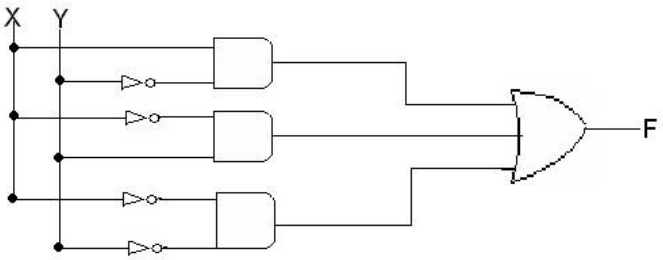

(a) Write the equivalent expression for the following Logic Circuit :

(b) Write the POS form of a Boolean Function F, Which is represented by the following truth table:

X	Y	Z	F
0	0	0	1
0	0	1	1
0	1	0	0
0	1	1	1
1	0	0	0
1	0	1	1
1	1	0	0
1	1	1	0

(c) Reduce the following Boolean expression using K – Map :

F(A, B, C, D,) = ∑(0,1,2,3,4,5,10,11,15)

9.

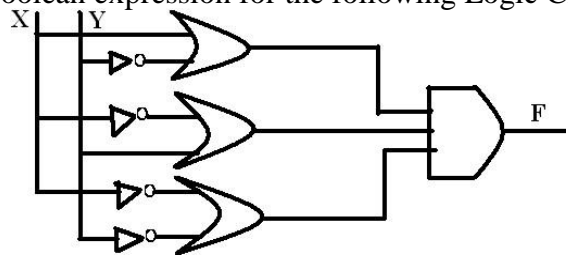

(a) Write the equivalent Boolean expression for the following Logic Circuit:

(b) Write the SOP form of a Boolean Function F, Which is represented by the following truth table:

A	B	C	F
0	0	0	1
0	0	1	0
0	1	0	0
0	1	1	1
1	0	0	0
1	0	1	0
1	1	0	1
1	1	1	1

(c) Reduce the following Boolean expression using K – Map :

F(A, B, C, D,) = Π (0,1,2,3,4,5,10,11,15)

10 (a) Give the following truth table, derive a sum of product (SOP) and Product of Sum (POS) Form of Boolean expression from it:

A	B	C	F(A,B,C)
0	0	1	1
0	1	0	0
0	1	1	1
1	0	0	0
1	0	1	1
1	1	0	1
1	1	1	0

(b) Obtain a simplified form for the following Boolean Expression using Karnaugh Map:

F(a,b,c,d) = ∑(0,1,2,4,5,7,8,9,10,11,14)

11. (a) State De Morgan's Laws. Verify one of the De Morgan's Laws using a truth table.
(b) Verify X.Y'Z+X.Y'Z'+X'.Y'Z = X.Y' + Y'.Z algebraically.
(c) Write the dual of the Boolean Expression:

(B'+C).A

(d) Obtain a simplified form for a Boolean Expression:

F(U,V,W,Z) = ∑(0,2,3,4,7,9,10,13,14,15)

12. (a) Prove XY + YZ + Y'Z =XY + Z , algebraically.
(b) Obtain the simplified form, of a Boolean expression using Karnaugh map.

F(w,x,y,z)=∑(2,3,6,10,11,14)

(c) Represent the Boolean expression (X+Y)(Y+Z)(X+Z) with help of NOR gates only.
(d) Given the following truth table, write the product of sums form of the function.

x	y	z	F
0	0	0	0
0	0	1	1
0	1	0	1
0	1	1	0
1	0	0	1
1	0	1	0
1	1	0	0
1	1	1	1

13.(a) State and verify Duality Principle.
(b) Prove algebraically: x'y'z' + x'y'z + x'yz' + x.y'z = x' + y'
(c) If F(a,b,c,d) = Π (0,1,3,4,5,7,8,9,11,12,13,15), Obtain the simplified form using K-map**.**
(d)

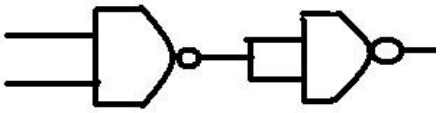

Seven inverters are cascaded one after another. What is the output if the input is 1? (e) Given the following circuit:

What if the output if (i) both inputs are FALSE(0) (ii) one is FALSE and the other is TRUE.

14.(a) Prove X'.Y+Y'.Z=X'.Y.Z+X'.Y'.Z'+X.Y'.Z+X'.Y'.Z algebraically.
(b) Obtain simplified form for a boolean expression
F(x,y,z,w)= ∑ (1,3,4,5,7,9,11,12,13,15) using Karnaugh Map.
(d) Represent the Boolean expression X'Y+Y'Z with the help of NAND gates only.
(e) Write the Sum of Products form of the function G(U,V,W) . Truthe table representation of G is as follows:

U	V	W	G
0	0	0	0
0	0	1	0
0	1	0	1
0	1	1	1
1	0	0	1
1	0	1	0
1	1	0	0
1	1	1	1

15. (a) Prove x+x'y=x+y algebraically.

(b) Write the dual of the Boolean expression

(x+y).(x'+y')

(c) Minimise F(w,x,y,z) using Karnaugh map.

F (w,x,y,z) = ∑ (0,4,8,12)

(d) Represent the Boolean expression (x+y)(y+z)(z+x) with the help of NOR gates only.

(e) Write sum of product form of the function F(x,y,z). The truth table representation for the function F is given below:

x	y	z	f
0	0	0	0
0	0	1	1
0	1	0	0
0	1	1	0
1	0	0	1
1	0	1	0
1	1	0	1
1	1	1	1

ALL THE BEST